1.

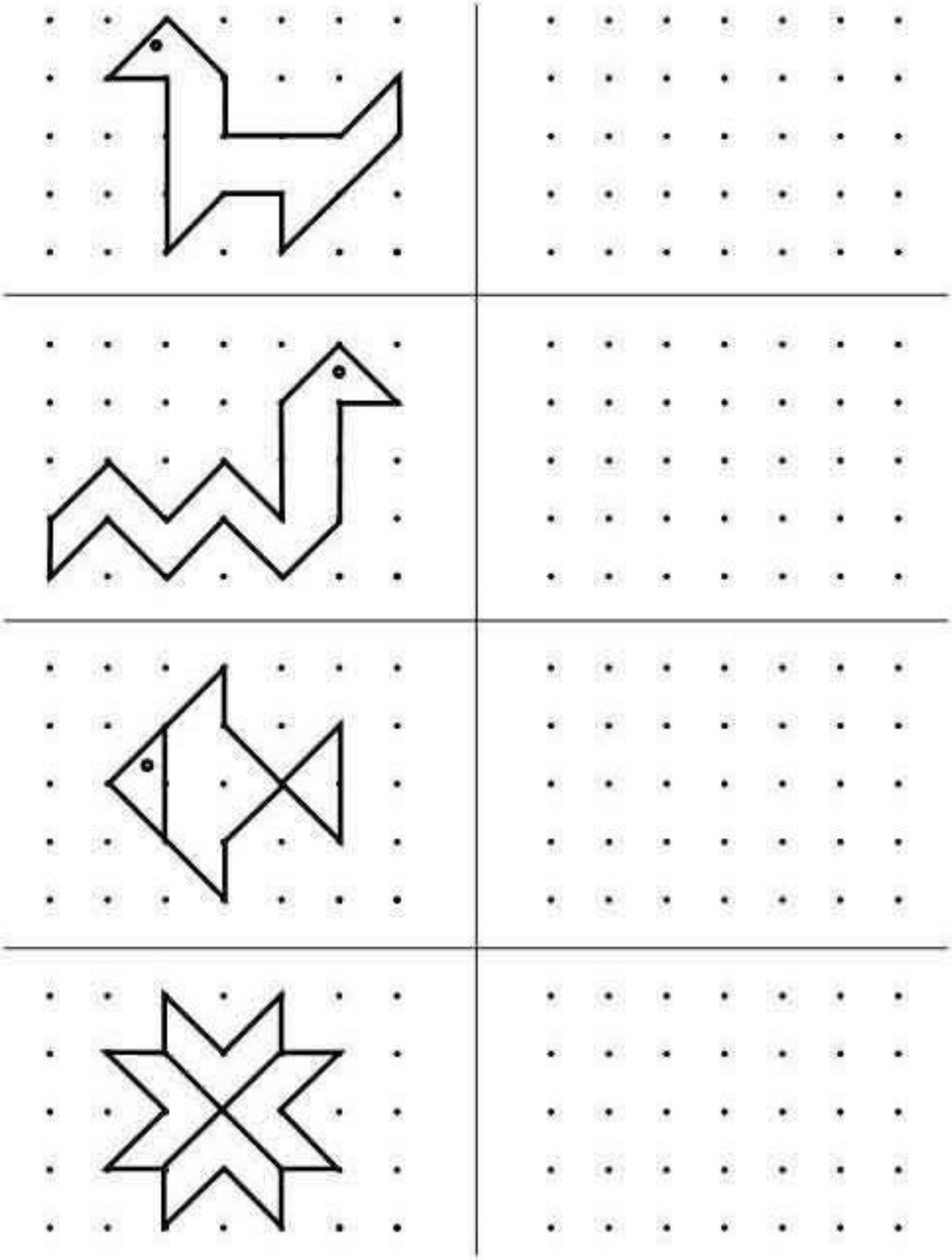

Narysuj odbicie lustrzane.

2.

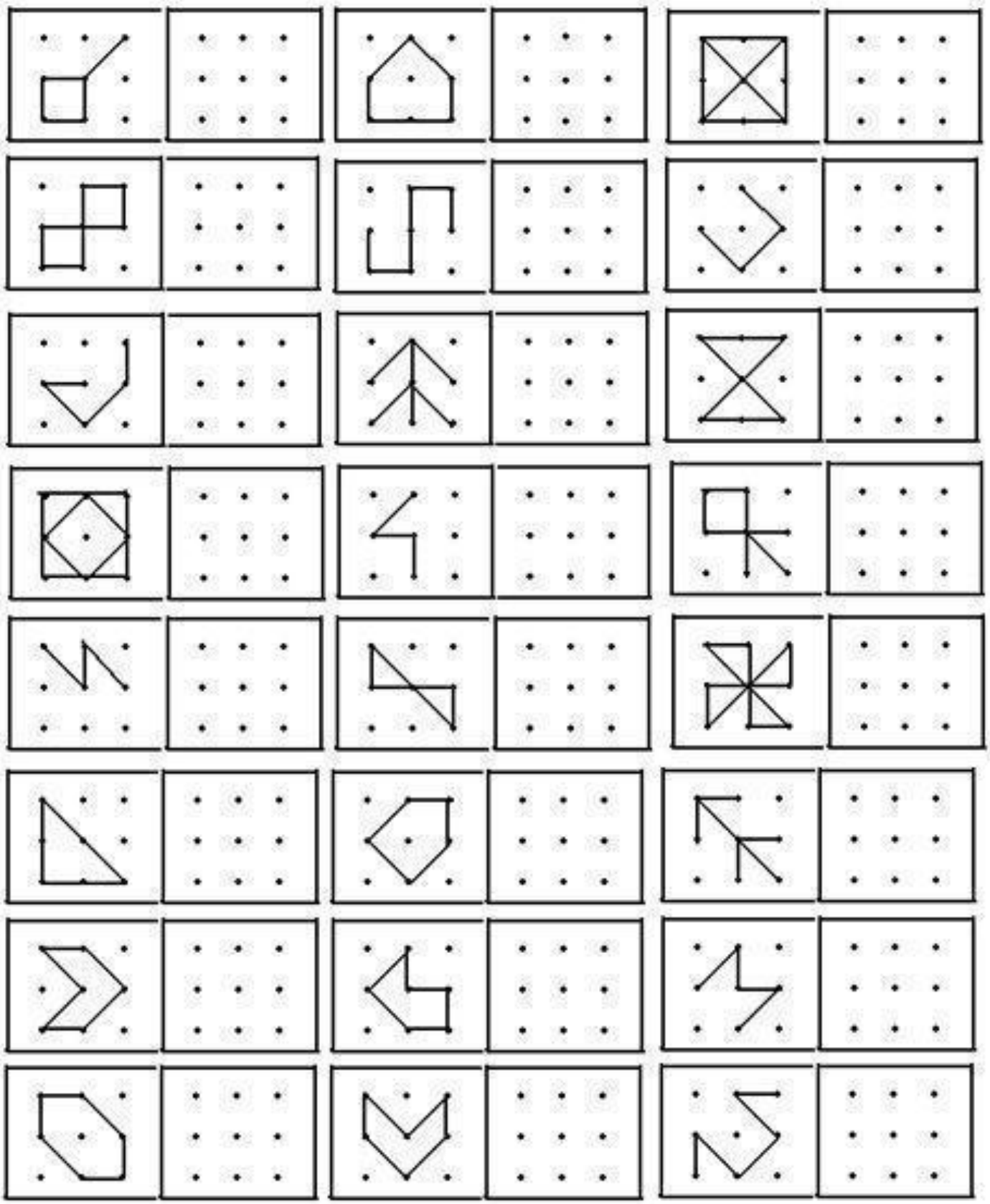

Odwzoruj rysunki.

3.

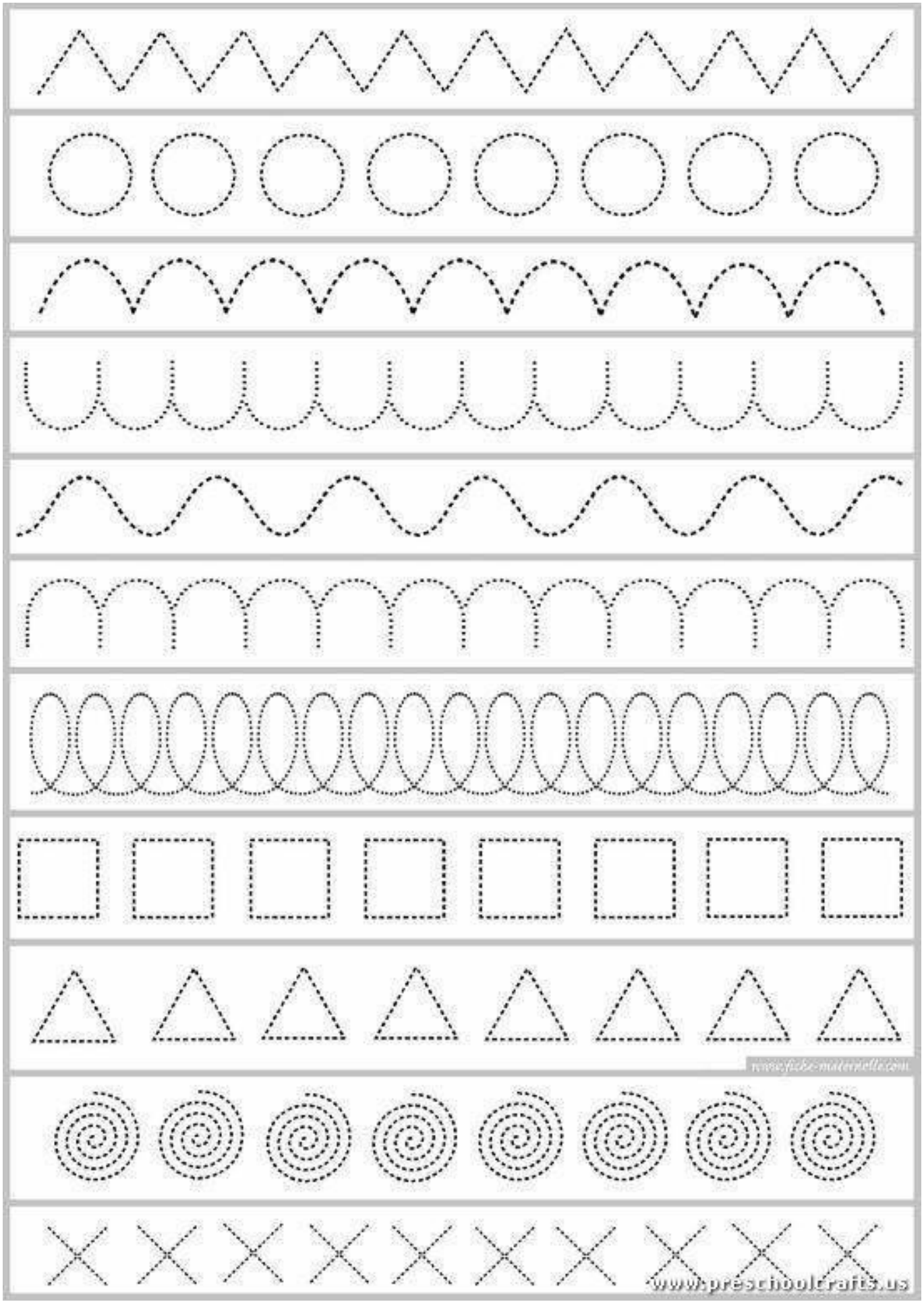

Rysuj po śladzie.

4.

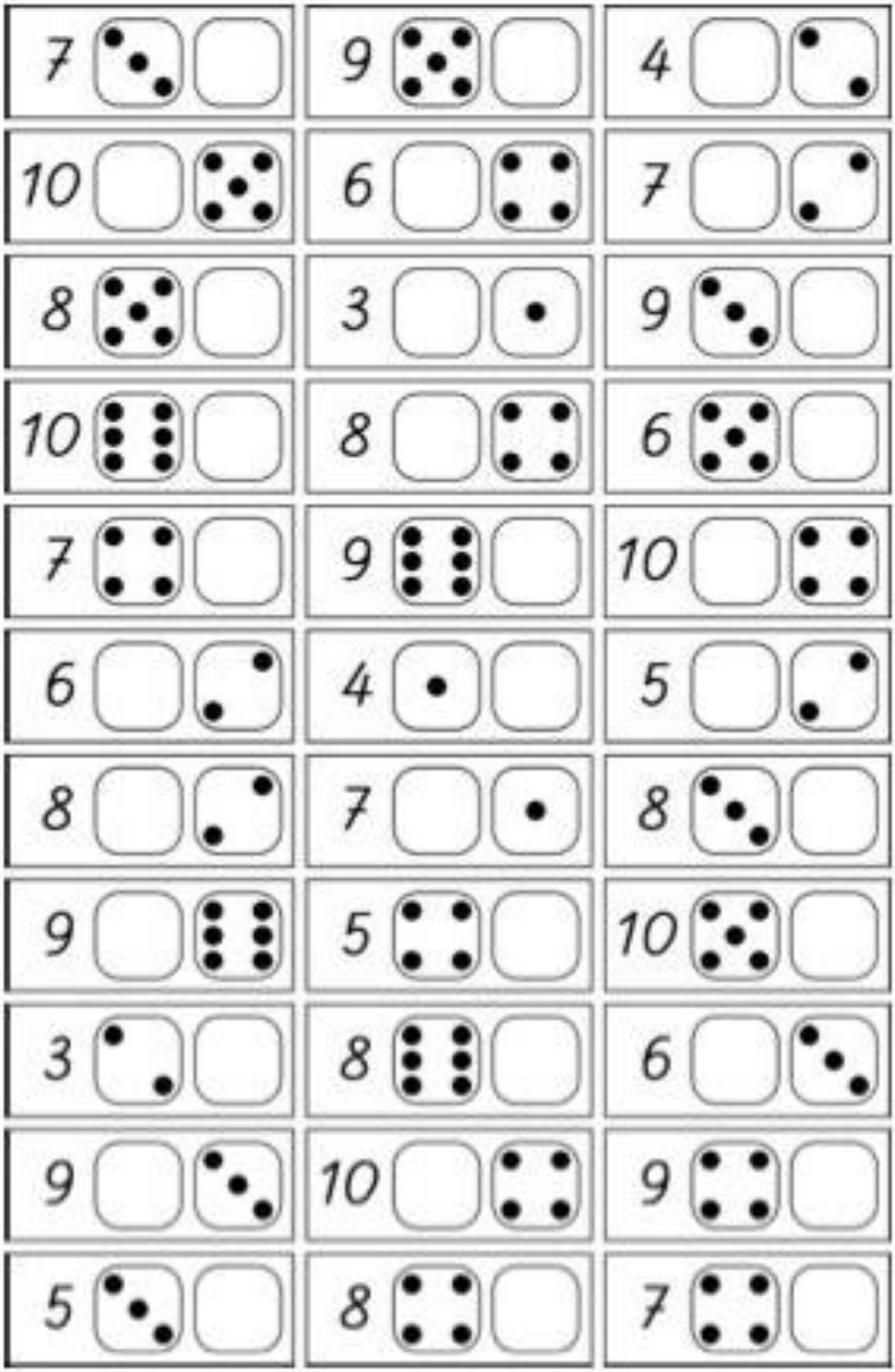

Dorysuj tyle kropek na pustej kostce, by razem z drugą kostką utworzyły liczbę po lewej stronie prostokąta.

5. Wskaż, która cyfra oznacza liczbę kropek na biedronce.

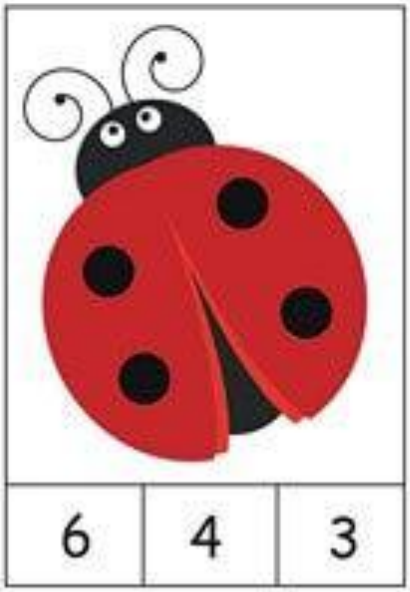

6	4	3

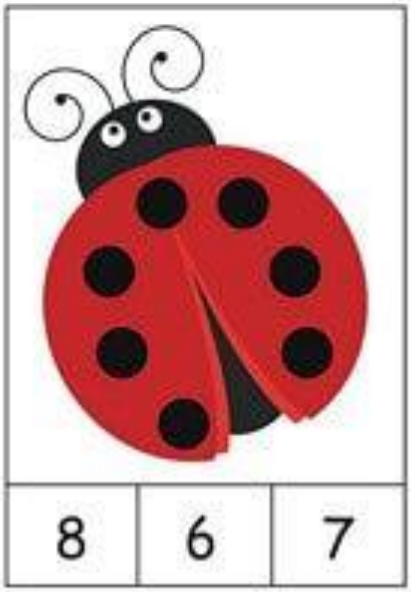

8	6	7

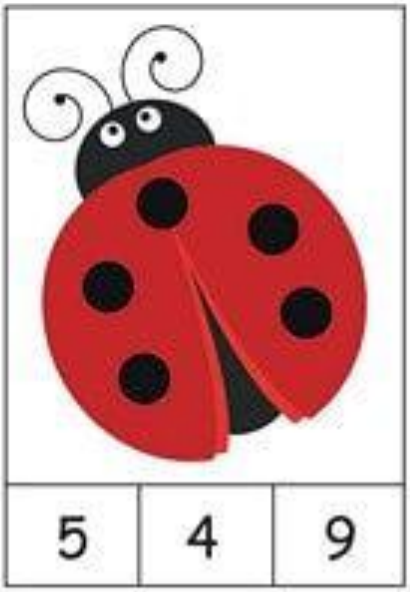

5	4	9

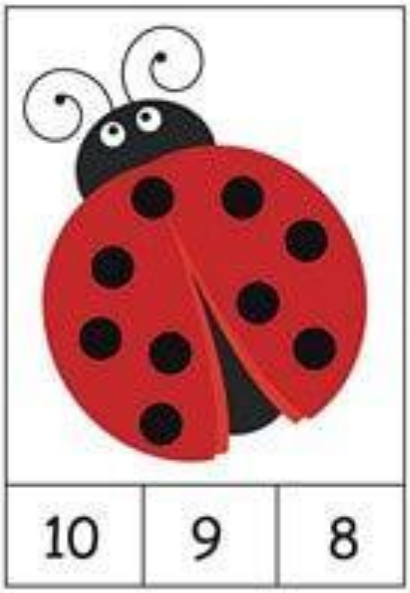

10	9	8

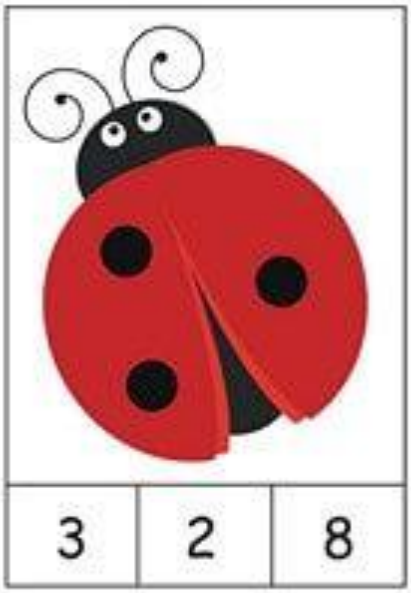

3	2	8

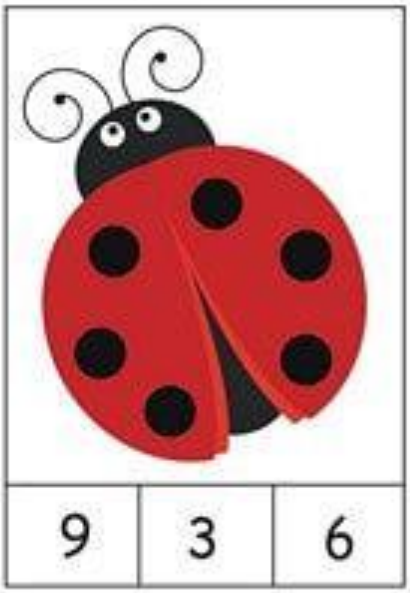

9	3	6

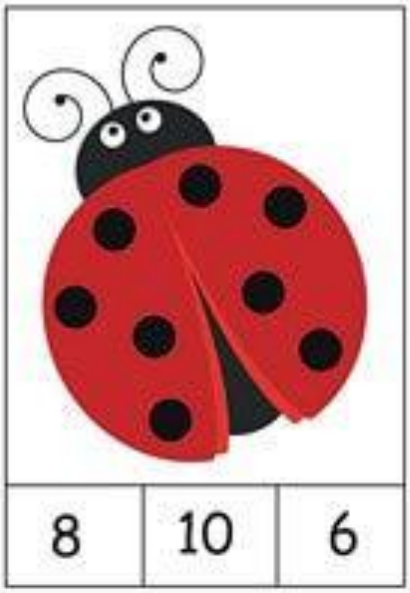

8	10	6

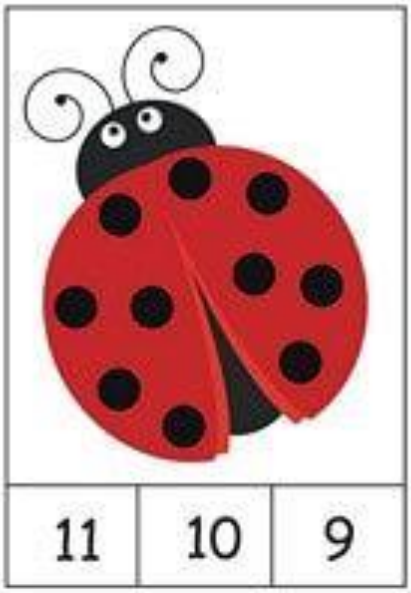

11	10	9

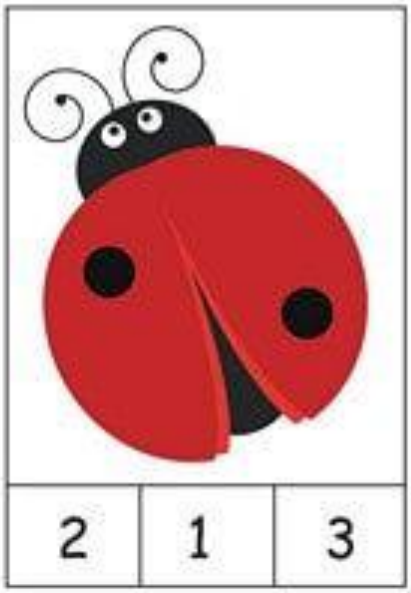

2	1	3

6.

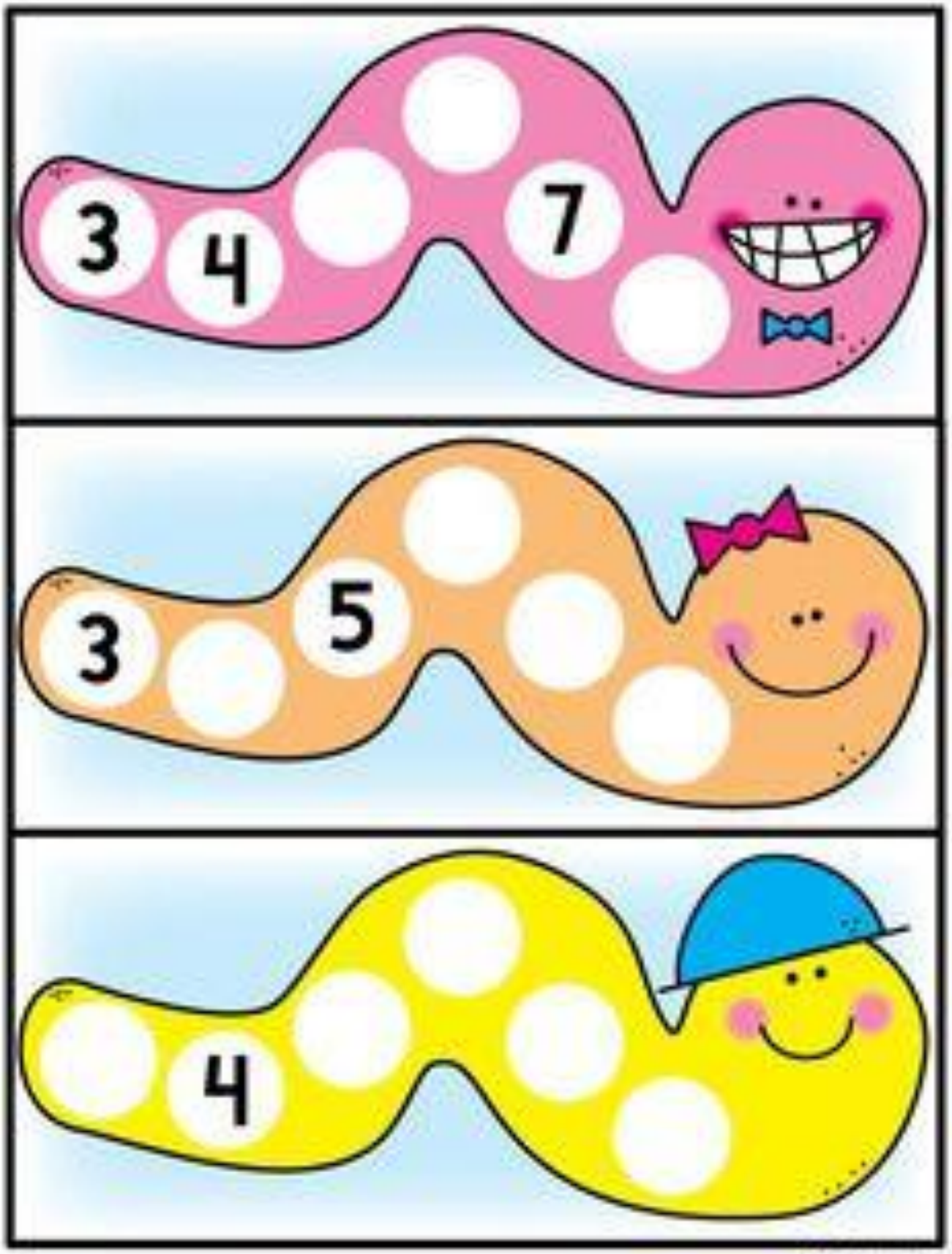

Uzupełnij ciąg cyfr.

© From the Pond